Physics

SECTION – A

- This section contains SEVEN Questions.
- Each question has four options (a), (b), (c) and (d). ONE OR MORE THAN ONE of these four options is (are) correct.
- For each question, darken the bubble(s) corresponding to the all the correct option(s) in the ORS.
- For each question, marks will be awarded in one of the following categories:
  FULL Marks: +4 If only the bubble(s) corresponding to all the correct option(s) is (are) darkened
  Partial Marks: +1 for darkening a bubble corresponding to each correct option, provided NO incorrect option is darkened
  Zero: 0 If none of the bubbles is darkened.
  Negative Marks: -2 In all other cases.
- For example, if (a), (c) and (d) are all the correct options for a question, darkening all these three will get +4 marks; darkening only (a) and (d) will get +2 marks; and darkening (a) and (b) will get -2 marks, as a wrong option is also darkened

1.

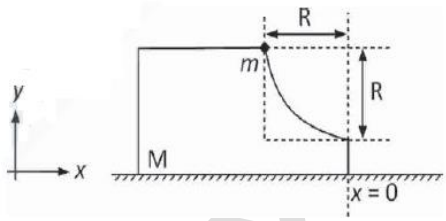

A block of mass M has a circular cut with a frictionless surface as shown. The block rests on the horizontal frictionless surface of a fixed table. Initially the right edge of the block is at x = 0, in a co-ordinate system fixed to the table. A point mass m is released from rest at the topmost point of the path as shown and it slides down. When the mass loses contact with the block, its position is x and the velocity is v. At that instant, which of the following options is/are correct?

(a) The velocity of the point mass m is: $v = \sqrt{\frac{2gR}{1+\frac{m}{M}}}$

(b) The velocity of the block M is : $V = -\frac{m}{M}\sqrt{2gR}$

(c) The position of the point mass is : $x = -\sqrt{2}\frac{mR}{M+m}$

(d) The x component of displacement of the center of mass block M is : $\frac{mR}{M+m}$

2.

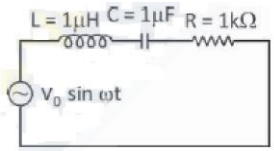

In the circuit shown, L = 1μH, C = 1 μF and R = 1 kΩ. They are connected in series with an a.c. source $V = V_0 \sin \omega t$ as shown. Which of the following options is/are correct?

Next Education India Pvt. Ltd. All rights reserved.

(a) At ω ~ 0 the current flowing through the circuit becomes nearly zero
(b) At ω >> 10^6 rad. S^{-1}, the circuit behaves like a capacitor
(c) The frequency at which the current will be in phase with the voltage is independent of R
(d) The current will be in phase with the voltage is ω = 10^4 rad s^{-1}

3.

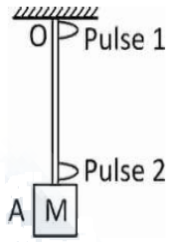

A block M hangs vertically at the bottom end of a uniform rope of constant mass per unit length. The top end of the rope is attached to a fixed rigid support at O. A transverse wave pulse (Pulse 1) of wavelength λ_0 is produced at point O on the rope. The pulse takes time T_{OA} to reach point A. If the wave pulse of wavelength λ_0 is produced at point A (Pulse 2) without disturbing the position of M it takes time T_{A0} to reach point). Which of the following options is/are correct?

(a) The velocities of the two pulses (Pulse 1 and Pulse 2) are the same at the midpoint of rope
(b) The velocity of any pulse along the rope is independent of its frequency and wavelength
(c) The wavelength of Pulse 1 becomes longer when it reaches point A
(d) The time $T_{A0} = T_{OA}$

4. A flat plate is moving normal to its plane through a gas under the action of a constant force F. The gas is kept at a very low pressure. The speed of the plate v is much less than the average speed u of the gas molecules. Which of the following options is/are true?
(a) The pressure difference between the leading and training faces of the plate is Proportional to uv
(b) The plate will continue to move with constant non-zero acceleration, at all times
(c) At a later time external force F balances the resistive force
(d) The resistive force experienced by the plate is proportional to v

5. A human body has a surface area of approximately a m^2. The normal body temperature is 10 K above the surrounding room temperature T_0. Take the room temperature to be T_0 = 300K.
For T_0 = 300K, the value of σT_0^4 = 460 Wm^{-2} (where σ is the Stefan-Boltzmann constant).
Which of the following options is/are correct?
(a) Reducing the exposed surface area of the body (e.g. by curling up) allows humans to maintain the same body temperature while reducing the energy lost by radiation
(b) If the body temperature rises significantly then the peak in the spectrum of electromagnetic radiation emitted by the body would shift to longer wavelengths
(c) The amount of energy radiated by the body in 1 second in close to 60 Joules
(d) If the surrounding temperature reduces by a small amount $\Delta T_0 << T_0$, then to maintain the same body temperature the same (living) human being needs to radiate $\Delta W = 4\sigma T_0^3 \Delta T_0$ more energy per unit time

Next Education India Pvt. Ltd. All rights reserved.

6. For an isosceles prism of angle A and refractive index μ, it is found that the angle of minimum deviation δ_m = A. Which of the following options is/are correct?
   (a) At minimum deviation, the incident angle i_1 and the refracting angle r_1 at the first refracting surface are related by $r_1 = (i_1/2)$
   (b) For this prism, the refractive index μ and the angle of prism a are related as $A = \frac{1}{2}\cos^{-1}\left(\frac{\mu}{2}\right)$
   (c) For the angle of incidence i_1 = A, the ray inside the prism is parallel to the base of the prism
   (d) For this prism, the emergent ray at the second surface will be tangential to the surface when the angle of incidence at the first surface is $i_1 = sin^{-1}\left[\sin A\sqrt{4cos^2\frac{A}{2} - 1} - \cos A\right]$

7.

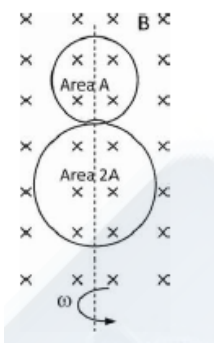

A circular insulated copper wire loop is twisted to from two loops of area A and 2A as shown in the figure. At the point of crossing the wires remain electrically insulated from each other.
   The entire loop lays in the plane (of the paper) a uniform magnetic field $\vec{B}$ point into the plane of the paper. At t = 0, the loop starts rotating about the common diameter as axis with a constant angular velocity ω in the magnetic field. Which of the following option is/are correct?

   (a) The amplitude of the maximum net emf induced due to both the loops is equal to amplitude of maximum emf induced in the smaller loop alone
   (b) The rate of change of the flux is maximum when the plane of the loops is perpendicular to plane of the paper
   (c) The net emf induced due to both the loops is proportional to cos ωt
   (d) The emf induced in the loop is proportional to the sum of the areas of the two loops

SECTION – B

- This section contains FIVE Questions.
- The answer to each question is a SINGLE DIGIT INTEGER ranging from 0 to 9, both inclusive.
- For each question, darken the bubble corresponding to the correct integer in the ORS.
- For each question, marks will be awarded in one of the following categories:
  Full Marks : +3 if only the bubble corresponding to the correct answer is darkened.
  Zero marks : 0 In all other cases.

8. An electron in a hydrogen atom undergoes a transition from an orbit with quantum number n_1 to another with quantum number n_f. V_i and V_f are respectively the initial and potential energies of the electron. If $\frac{v_i}{v_f} = 6.25$, then the smallest possible n_f is _____ .
9.

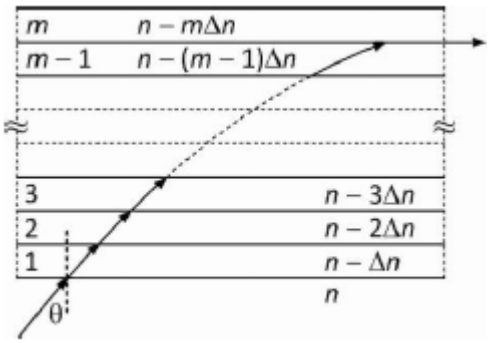

A monochromatic light is travelling in a medium of refractive index n = 1.6. It enters a stack of glass layers from the bottom side at an angle θ = 30°. The interfaces of the glass layers are parallel to

Next Education India Pvt. Ltd. All rights reserved.

each other. The refractive indices of different glass layers are monotonically decreasing as $n_m = n - m\Delta n$, where n_m is the refractive index of the mth slab and $\Delta n = 0.1$ (see the figure). The ray is refracted out parallel to the interface between the $(m-1)^{th}$ and m^{th} slabs from the right side of the stack. What is the value of m?

10. ^{131}I is an isotope of Iodine that β decays to an isotope of Xenon with a half-life of 8 days. A small amount of a serum labelled with ^{131}I is injected into the blood of a person. The activity of the amount of ^{131}I injected was 2.4×10^5 Becquerel (Bq). It is known that the injected serum will get distributed uniformly in the blood stream in less than half an hour. After 11.5 hours, 2.5 ml of blood is drawn from the person's body, and gives an activity of 115 Bq. The total volume of blood in the person's body, in liters is approximately. (you may use $e^x \approx 1 + x$ for $|x| << 1$ and $2 \approx 0.7$).

11. A stationary source emits sound of frequency $f_0 = 492$Hz. The sound is reflected by a large car approaching the source with a speed of 2 ms^{-1}. The reflected signal is received by the source and superposed with the original. What will be the beat frequency of the resulting signal in Hz? (Given that the speed of sound in air is 330 ms^{-1} and the car reflects the sound at the frequency it has received).

12. A drop of liquid of radius $R = 10^{-2}$m having surface tension $S = \frac{0.1}{4\pi}Nm^{-1}$ divides itself into K identical drops. In this process the total change in the surface energy $\Delta U = 10^{-3}$J. If $K = 10\alpha$ then the value of α is _____.

SECTION – C

- This section contains SIX questions of matching type
- This section contains TWO tables (each having 3 columns and 4 rows)
- Based on each table, three are THIREE questions
- Each question has FOUR options (a), (b), (c) and (d) ONLY ONE of these four options is correct
- For each question, darken the bubble corresponding to the correct option in the ORS
- For each question, marks will be awarded in one the following categories:

Full Marks	: +3	If only the bubble corresponding to the correct option is darkened
Zero Marks	: 0	If none of the bubble is darkened
Negative Marks	: -1	In all other cases

Next Education India Pvt. Ltd. All rights reserved.

Answer Q.13, Q.14 and Q.15 by appropriately matching the information given in the three columns of the following table.

A charged particle (electron or proton) is introduced at the origin (x = 0, y = 0, z = 0) with a given initial velocity $\vec{v}$ A uniform electric field $\vec{E}$ and a uniform magnetic field $\vec{B}$ exist everywhere. The velocity $\vec{v}$, electric field $\vec{E}$ and magnetic field $\vec{B}$ are given in columns 1, 2 and 3, respectively. The quantities E_0, B_0 are positive in magnitude.

Column 1		Column 2		Column 3	
(I)	Electron with $\vec{v} = 2\frac{E_0}{B_0}\,\hat{x}$	(i)	$\vec{E} = E_0\hat{z}$	(P)	$\vec{B} = -B_0\hat{x}$
(II)	Electron with $\vec{v} = 2\frac{E_0}{B_0}\,\hat{y}$	(ii)	$\vec{E} = -E_0\hat{y}$	(Q)	$\vec{B} = -B_0\hat{x}$
(III)	Proton with $\vec{v} = 0$	(iii)	$\vec{E} = -E_0 x$	(R)	$\vec{B} = -B_0\hat{y}$
(IV)	Proton with $\vec{v} = 2\frac{E_0}{B_0}\,\hat{x}$	(iv)	$\vec{E} = E_0\hat{x}$	(S)	$\vec{B} = -B_0\hat{z}$

13. In which case will the particle move in a straight line with constant velocity?

(a) (IV) (i) (S) (b) (III) (ii) (R) (c) (III) (iii) (P) (d) (II) (iii) (S)

14. In which case would the particle move in a straight line along the negative direction of y-axis (i.e., move along -$\hat{y}$)?

(a) (III) (iii) (P) (b) (III) (ii) (R) (c) (IV) (ii) (S) (d) (II) (iii) (Q)

15. In which case will the particle describe a helical path with axis along the positive z direction?

(a) (III) (iii) (P) (b) (II) (ii) (R) (c) (IV) (ii) (R) (d) (IV) (i) (S)

Answer Q.16, Q.17 and Q.18 by appropriately matching the information given in the columns of the following table.

An ideal gas is undergoing a cyclic thermodynamic process in different ways as shown in the corresponding P-V diagrams in column 3 of the table. Consider only the path from state 2. W denotes the corresponding work done on the system. The equations and plots in the table have standard notations as used in thermodynamic processes. Here γ is the ratio of heat capacities at constant pressure and constant volume. The number of moles in the gas in n

Column 1		Column 2		Column 3	
(I)	$W_{1\to2} = \frac{1}{\gamma-1}(P_2V_2 - P_1V_1)$	(i)	Isothermal	(P)	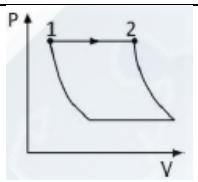
(II)	$W_{1\to2} = -PV_2 + PV_1$	(ii)	Isochoric	(Q)	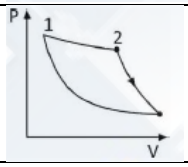

Next Education India Pvt. Ltd. All rights reserved.

(III)	$W_{1\to2} = 0$	(iii)	Isobaric	(R)	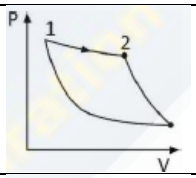
(IV)	$W_{1\to2} = nRT\ in\ \left(\frac{V_2}{V_1}\right)$	(iv)	Adiabatic	(S)	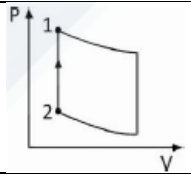

16. Which of the following options is the only correct representation of a process in which $\Delta U = \Delta Q - P\Delta V$?
(a) (I) (iv) (R) (b) (III) (iii) (P) (c) (II) (iii) (P) (d) (II) (iii) (S)

17. Which one of the following options correctly represents a thermodynamic process that is used as a correction in the determination of the speed of sound in an ideal gas?
(a) (I) (iv) (Q) (b) (III) (iv) (R) (c) (I) (ii) (Q) (d) (IV) (ii) (R)

18. Which one of the following options is the correct combination?
(a) (IV) (ii) (S) (b) (III) (II) (s) (c) (II) (iv) (R) (d) (II) (iv) (P)

NextGurukul

Next Education India Pvt. Ltd. All rights reserved.

Chemistry

SECTION – A

- This section contains SEVEN questions.
- Each question has FOUR options (a), (b), (c) and (d). ONE OR MORE THAN ONE of these four options is (are) correct.
- For each question, darken the bubble(s) corresponding to the all the correct option(s) in the ORS.
- For each question, marks will be awarded in one of the following categories:

  Full Marks : +4 If only the bubble(s) corresponding to all the correct option(s) is (are) darkened

  Partial Marks : +1 For darkening a bubble corresponding to each correct option, provided NO incorrect option is darkened

  Zero Marks : 0 If none of the bubbles is darkened.

  Negative Marks : -2 In all other cases.
- For example, if (a), (c) and (d) are all the correct options for a question, darkening all these three will get +4 marks; darkening only (a) and (d) will get +2 marks; and darkening (a) and (b) will get +2 marks; and darkening (a) and (b) will get -2 marks, as a wrong option is also darkened

19.

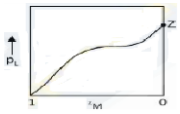

For a solution formed by mixing liquids L and M, the vapour pressure of L plotted against the mole fraction of M in solution is shown in the following figure. Here χ_L and χ_M represent mole fractions of L and M, respectively, in the solution. The correct statement(s) applicable to this system is (are):

(a) The point Z represent vapour pressure of pure liquid M and Raoult's law is obeyed when $\chi_L \rightarrow 0$

(b) Attractive intermolecular interactions between L-L in pure liquid L and M-M in pure liquid M are stronger than those between L-M when mixed in solution.

(c) The point Z represents vapour pressure of pure liquid L and Raoult's law is obeyed when $\chi_L \rightarrow 1$

(d) The point Z represents vapour pressure of pure liquid M and Raoult's law is obeyed from $\chi_L = 0$ to $\chi_L = 1$

20. The correct statement(s) about the oxoacids, $HClO_4$ and HClO, is(are):

(a) The conjugate base of $HClO_4$ is weaker base than H_2O

(b) The central atom in both $HClO_4$ and HClO is sp^3 hybridized

(c) $HClO_4$ is more acidic than HClO because of the resonance stabilization of its anion

(d) $HEIO_4$ is formed in the reaction between $C1_2$ and H_2O

21.

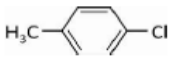

The IUPAC name(s) of the following compound is (are):

(a) 4-chlorotoluene (b) 4-methylchlorobenzene

(c) 1-chloro-4-methylbenzeno (d) 1-methy-4-chlorobenzene

Next Education India Pvt. Ltd. All rights reserved.

22. Addition of excess aqueous ammonia to a pink coloured aqueous solution of $MCl_2.6H_2O$ (X) and NH_4C1 gives an octahedral complex Y in the presence of air. In aqueous solution, complex Y behaves ad 1:3 electrolyte. The reaction of X with excess HCI at room temperature results in the formation of a blue coloured complex Z. The calculated spin only magnetic moment of X and Z is 3.87 B.M., whereas it is zero for complex Y. Among the following options, which statement(s) is (are) correct?
    (a) Z is a tetrahedral complex
    (b) The hybridization of the central metal ion in Y is $d^2 sp^3$
    (c) Addition of silver nitrate to Y gives only two equivalents of silver chloride
    (d) When X and Z are in equilibrium at 0°C, the colour of the solution is pink

23.

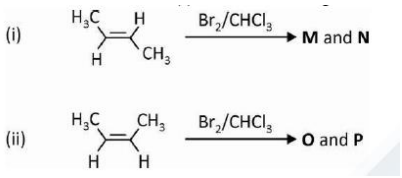

The correct statement(s) for the following addition reactions is (are)

    (a) (M and O) and (N and P) are two pairs of enantiomers
    (b) O and P are identical molecules
    (c) Bromination proceeds through trans-addition in both the reactions
    (d) (M and O) and (N and P) are two pairs of diastereomers

24. An ideal gas is expanded from (p_1, V_1, T_1) to (p_2, V_2, T_2) under different conditions. The correct statement(s) among the following is (are)
    (a) The work done on the gas is maximum when it is compressed irreversibly from (p_2, V_2) to (p_1, V_1) against constant pressure p_1
    (b) If the expansion is carried out freely, it is simultaneously both isothermal as well as adiabatic.
    (c) If the expansion is carried out freely, it is simultaneously both isothermal as well as adiabatic.
    (d) The work done by the gas is less when it is expanded reversibly from V_1 to V_2 under adiabatic conditions as compared to that when expanded reversibly from V_1 to V_2 under isothermal conditions.

25. The colour of the X_2 molecules of group 17 elements changes gradually from yellow to violet down the group. This is due to:

    (a) decrease in ionization energy down the group
    (b) decrease in HOMO-LUMO gap down the group
    (c) decreases in π^* - σ^* gap down the group
    (d) the physical state of X_2 at room temperature changes from gas to solid down the group.

Next Education India Pvt. Ltd. All rights reserved.

SECTION – B

- This section contains FIVE questions.
- The answer to each question is a SINFLE DIGIT INTEGER ranging from 0 to 9, both inclusive.
- For each question, darken the bubble corresponding to the correct integer in the ORS.
- For each question, marks will be awarded in one of the following categories.
  Full Marks : +3 If only the bubble corresponding to the correct answer is darkened.
  Zero Marks : 0 In all other cases.

26. The sum of the number of lone pair of electrons on each central atom in the following species is $[teBr_6]^{2-}$, $[BrF_2]^{2+}$, SNF_3, and $[XeF_3]^-$
(Atomic numbers : N = 7, F = 9, S = 16, Br = 35, Te = 52, Xe = 54)

27. The conductance of a 0.0015 M aqueous solution of a weak monobasic acid was determined by using a conductivity cell consisting of platinized Pt electrodes. The distance between the electrodes is 120 cm with an area of cross section of 1 cm^2. The conductance of this solution was found to be 5×10^{-7} S. The pH of the solution is 4. The value of limiting molar conductivity (A_m^0) of this weak monobasic acid in aqueous solution is $Z \times 10^2 Scm^{-1} mol^{-1}$. The value of Z is _____.

28.

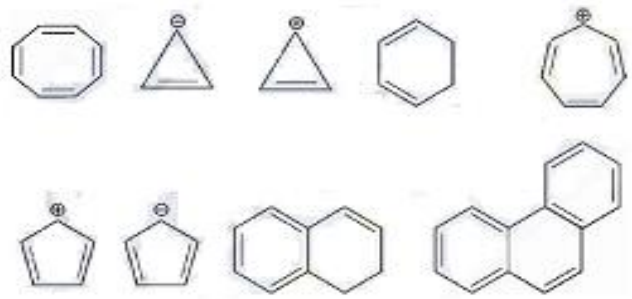

Among the following, the number of aromatic compound(s) is _____.

29. Among H_2, He_2^+, Li_2, Be_2, B_2, C_2, N_2, O_2^- and F_2, the number of diamagnetic species is _____.
(Atomic numbers: H = 1, He = 2, Li = 3, Be = 4, B = 5, C = 6, N = 7, O = 8, F = 9)

30. A crystalline solid of a pure substance has a face – centered cubic structure with a cell edge of 400 pm. If the density of the substance in the crystal is 8 g cm^{-3}, then the number of atoms present in 256 g of the crystal is $N \times 10^{24}$. The value of N is _____.

SECTION – C

- This section contains SIX questions of matching type
- This section contains TWO tables (each having 3 columns and 4 rows)
- Based on each table, three are Three question
- Each question has FOUR options (a), (b), (c) and (d) ONLY ONE of these four options in correct
- For each question, darken the bubble corresponding to the correct option in the ORS
- For each question, marks will be awarded in one of the following categories:
  Full Marks : +3 If only the bubble corresponding to the correct option is darkened
  Zero Marks : 0 If none of the bubble is darkened
  Negative Marks : -1 In all other cases

Next Education India Pvt. Ltd. All rights reserved.

Answer Q.31, Q.32 and Q.33 by appropriately matching the information given in the three columns of the following table.

The wave function, $\psi_{n,l,ml}$ is a mathematical function whose value depends upon spherical polar coordinates (r, θ, ∅)of the electron and characterized by the quantum numbers n, l and m_l. Here r is distance from nucleus, θ is colatitude and ∅ is azimuth. In the mathematical functions given in the Table, Z is atomic number and a_0 is Bohr radius.

Column 1		Column 2		Column 3	
(I)	ls orbital	(i)	$\psi_{n,lml} \propto \left(\frac{Z}{a_0}\right)^{\frac{3}{2}} e^{-\left(\frac{zx}{a_0}\right)}$	(P)	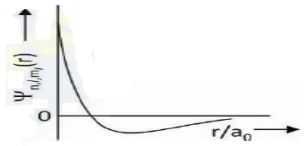
(II)	2s orbital	(ii)	One radial node	(Q)	Probability density at nucleus $\propto \frac{1}{a_0^3}$
(III)	$2p_z$ orbital	(iii)	$\psi_{n,lml} \propto \left(\frac{Z}{a_0}\right)^{\frac{5}{2}} re^{-\left(\frac{zx}{2a_0}\right)}\cos\theta$	(R)	Probability density is maximum at nucleus
(IV)	$3d_z^2$ orbital	(iv)	xy-plane is a nodal plane	(S)	Energy needed to excite electron from n = 2 state to n = 4 state is 27/∠ times the energy needed to excite electron from n = 2 state to n = 6 state

31. For He^+ ion, the only INCORRECT combination is:
(a) (I) (iii) (R) (b) (II) (ii) (Q) (c) (I) (i) (R) (d) (I) (i) (S)

32. For hydrogen atom, the only CORRECT combination is:
(a) (II) (i) (Q) (b) (I) (i) (P) (c) (I) (iv) (R) (d) (I) (i) (S)

33. For the given orbital in Column 1, the only CORRECT combination for hydrogen-like species is:
(a) (I) (ii) (S) (b) (IV) (iv) (R) (c) (II) (ii) (P) (d) (III) (iii) (P)

Answer Q.34, Q.35 and Q.36 by appropriately matching the information given in the three columns of the following table.

Column 1, 2 and 3 contain starting materials, reaction condition, and type of reactions, respectively.

Column 1		Column 2		Column 3	
(I)	Toluene	(i)	NaOH / Br_2	(P)	Condensation
(II)	Acetophenone	(ii)	Br_2/hv	(Q)	Carboxylation
(III)	Benzaldehyde	(iii)	$(CH_3CO)_2$ O/CH_3COOK	(R)	Substitution
(IV)	Phenol	(iv)	NaOH/CO_2	(S)	Halo form

34. The only CORRECT combination in which the reaction proceeds through radical mechanism is:
(a) (IV) (i) (Q) (b) (I) (ii) (R) (c) (III) (ii) (P) (d) (II) (iii) (R)

35. The only CORRECT combination that gives two different carboxylic acids is:

(a) (III) (iii) (P) (b) (IV) (iii) (Q) (c) (II) (iv) (R) (d) (I) (i) (S)

36. For the synthesis of benzoic acid, the only CORRECT combination is:
(a) (IV) (ii) (P) (b) (II) (i) (S) (c) (III) (iv) (R) (d) (I) (iv) (Q)

Next Education India Pvt. Ltd. All rights reserved.

Mathematics

SECTION – A

- This section contains SEVEN questions.
- Each question has Four options (a), (b), (c) and (d) ONE OR MORE THAN ONE of these four options is (are) correct.
- For each question, darken the bubble(s) corresponding to the all the correct option(s) in the ORS.
- For each question, marks will be awarded in one of the following categories:

  Full Marks : +4 If only the bubble(s) corresponding to all the correct option(s) is (are) darkened

  Partial Marks : +1 For darkening a bubble corresponding to each correct option, provided NO incorrect option is darkened

  Zero Marks : 0 If none of the bubbles is darkened.

  Negative Marks : -2 In all other cases.
- For example, if (a), (b), (c) and (d) are all the correct option for a question, darkening all these three will get +4 marks; darkening only (a) and (d) will get +2 marks; and darkening (a) and (b) will get -2 marks, as a wrong option is also darkened

37. Let a, b, x and y be real numbers such that a – b = 1 and y ≠ 0. If the complex number z = x + iy satisfies
Im $\left(\frac{az+b}{z+1}\right) = y$, then which of the following is (are) possible value(s) of x?
(a) $-1-\sqrt{1-y^2}$ (b) $1+\sqrt{1+y^2}$ (c) $-1+\sqrt{1-y^2}$ (d) $1-\sqrt{1+y^2}$

38. Let f : R → (0,1) be a continuous function. Then, which of the following function(s) has (have) the value zero at some point in the interval (0, 1)?
(a) $e^x - \int_0^x f(t)\sin t\, dt$ (b) $f(x) + \int_0^{\frac{\pi}{2}} f(t)\sin t\, dt$
(c) $x-\int_0^{\frac{\pi}{2}-x} f(t)\sin t\, dt$ (d) $x^9 - f(x)$

39. Lex X and Y be two events that P(X) = $\frac{1}{3}$, P(X|Y) = $\frac{1}{2}$ and P(Y|X) = $\frac{2}{5}$ then:
(a) P (Y) = $\frac{4}{15}$ (b) P(X ∪ Y) = $\frac{2}{5}$ (c) P(X|Y) = $\frac{1}{2}$ (d) P(X ∩ Y) = $\frac{1}{5}$

40. Let [x] be the greatest integer less than or equal to x. Then, at which of the following point (s) function f(x) = x cos (π(x + [x])) is discontinuous?
(a) x = 1 (b) x = -1 (c) x = 0 (d) x = 2

41. If 2x – y + 1 = 0 is a tangent to the hyperbola $\frac{x^2}{a^2} - \frac{y^2}{16} = 1$, then which of the following CANNOT be sides of a right angled triangle?
(a) a,4,2 (b) a,4,1 (c) 2a,4,1 (d) 2a,8,1

42. Which of the following is (are) NOT the square of a 3 × 3 matrix with real entries?
(a) $\begin{bmatrix}1&0&0\\0&1&0\\0&0&-1\end{bmatrix}$ (b) $\begin{bmatrix}-1&0&0\\0&-1&0\\0&0&-1\end{bmatrix}$ (c) $\begin{bmatrix}1&0&0\\0&1&0\\0&0&1\end{bmatrix}$ (d) $\begin{bmatrix}1&0&0\\0&-1&0\\0&0&-1\end{bmatrix}$

43. If a chord, which is not a tangent of the parabola $y^2 = 16x$ has the equation 2x + y = p, and midpoint (h, k), then which of the following is (are0 possible value(s) of p, h and k?
(a) p = -1, h = 1, k = -3 (b) p = 2, h = 3, k = -4
(c) p = -2, h = 2, k = -4 (d) p = 5, h = 4, k = -3

Next Education India Pvt. Ltd. All rights reserved.

SECTION – B

- This section contains FIVE questions.
- The answer to each question is a SINGLE DIGIT INTEGER ranging from 0 to 9, both inclusive.
- For each question, darken the bubble corresponding to the correct integer in the ORS.
- For each question, marks will be awarded in one of the following categories:
  Full Marks : +3 If only the bubble corresponding to the correct answer is darkened
  Zero Marks : 0 In all other cases

44. Let f : R → R be a differentiable function such that f(0) = 0, $f\left(\frac{\pi}{2}\right) = 3$and f' (0) = 1. If g(x) = $\int_x^{x/2}[f'(t)cosec\ t - \cot t\ f(t)dt\ for\ x \in \left(0, \frac{\pi}{2}\right)$, then $lim_{x\to 0} g(x) =$

45. Words of length 10 are formed using the letters A, B, C, D, E, F, G, H, I, J. Let x be the number of such words where no letter is repeated: and let y be the number of such words where exactly one letter is repeated twice and no other letter is repeated. Then, $\frac{y}{9x} =$

46. The sides of a right angled triangle are in arithmetic progression. If the triangle has area 24, then what is the length of its smallest side?

47. For how many values of p, the circle $x^2 + y^2 + 2x + 4y - p = 0$ and the coordinate axes have exactly three common points?

48. For a real number α, if the system $\begin{bmatrix} 1 & a & a^2 \\ a & 1 & a \\ a^2 & a & 1 \end{bmatrix}\begin{bmatrix} x \\ y \\ z \end{bmatrix} = \begin{bmatrix} 1 \\ -1 \\ 1 \end{bmatrix}$ of linear equations, has infinitely many solutions, then $1 + \alpha + \alpha^2 =$

SECTION – C

- This section contains SIX questions of matching type
- This section contains TWO tables (each having 3 columns and 4 rows)
- Based on each table, three are THREE questions
- Each question has FOUR options (a), (b), (c) and (d). ONLY ONE of these four options is correct
- For each question, darken the bubble corresponding to the correct option in the ORS
- For each question, marks will be awarded in one the following categories:
  Full Marks : +3 If only the bubble corresponding to the correct option is darkened
  Zero Marks : 0 If none of the bubble is darkened
  Negative Marks : -1 In all other cases

Paragraph for Questions 49 - 50

Column 1, 2 and 3 contains conics, equations of tangents to the conics and points of contact, resoectively.

Column 1		Column 2		Column 3	
(I)	$x^2 + y^2 = a^2$	(i)	My = m^2 x + a	(P)	$\left(\frac{a}{m^2}, \frac{2a}{m}\right)$

Next Education India Pvt. Ltd. All rights reserved.

(II)	$x^2 + a^2y^2 = a^2$	(ii)	$y = mx + a\sqrt{m^2+1}$	(Q)	$\left(\frac{-ma}{\sqrt{m^2+1}}, \frac{a}{\sqrt{m^2+1}}\right)$
(III)	$y^2 = 4ax$	(iii)	$y = mx + a\sqrt{a^2m^2-1}$	(R)	$\left(\frac{-a^2m}{\sqrt{a^2m^2+1}}, \frac{1}{\sqrt{a^2m^2+1}}\right)$
(IV)	$x^2 - a^2y^2 = a^2$	(iv)	$y = mx + a\sqrt{a^2m^2+1}$	(S)	$\left(\frac{-a^2m}{\sqrt{a^2m^2-1}}, \frac{-1}{\sqrt{a^2m^2-1}}\right)$

49. If a tangent to a suitable conic (Column 1) is found to be y = x + 8 and its point of contact is (8, 16), then which of the following options is the only CORRECT combination?
(a) (III) (ii) (Q) (b) (II) (iv) (R) (c) (I) (ii) (Q) (d) (III) (i) (P)

50. For $a = \sqrt{2}$, if a tangent is drawn to a suitable conic (Column 1) at the point of contact (-1, 1), then which of the following options is the only CORERCT combination for obtaining its equation?
(a) (I) (ii) (Q) (b) (III) (i) (P) (c) (II) (ii) (Q) (d) (I) (i) (P)

51. The tangent to a suitable conic (Column 1) at $\left(\sqrt{3}, \frac{1}{2}\right)$ is found to be $\sqrt{3}x + 2y = 4$, then which of the following option is the only CORERCT combination?
(a) (IV) (iii) (S) (b) (II) (iii) (R) (c) (II) (iv) (R) (d) (IV) (iv) (S)

Answer Q.52, Q.53 and Q.54 by appropriately matching the information given in the three columns for the following table.

Let $f(x) = x + log_e x - x\, log_e x, x \in (0, \infty)$.

- Column 1 contains information about zeros of $f(x), f'(x) and\ f''(x)$.
- Column 2 contains information about the limiting behavior of $f(x), f'(x) and\ f''(x)$ at infinity.
- Column 3 contains information about increasing/decreasing nature of $f(x) and\ f'(x)$.

Column 1		Column 1		Column 1	
(I)	$f(x) = 0\ for\ some\ x \in (1, e^2)$	(i)	$lim_{x\to\infty} f(x) = 0$	(P)	f is increasing in (0, 1)
(II)	$f(x) = 0\ for\ some\ x \in (1, e)$	(ii)	$lim_{x\to\infty} f(x) = -\infty$	(Q)	f is decreasing in (e, e^2)
(III)	$f(x) = 0\ for\ some\ x \in (0,1)$	(iii)	$lim_{x\to\infty} f'(x) = -\infty$	(Q)	f is increasing in (0, 1)
(IV)	$f(x) = 0\ for\ some\ x \in (1, e)$	(iv)	$lim_{x\to\infty} f''(x) = -\infty$	(S)	f is decreasing in (e, e^2)

52. Which of the following options is the only CORRECT combination?
(a) (I) (i) (P) (b) (IV) (iv) (S) (c) (III) (iii) (R) (d) (II) (ii) (Q)

53. Which of the following options is the only INCORRECT combination?
(a) (III) (i) (R) (b) (I) (iii) (P) (c) (II) (iii) (P) (d) (II) (iv) (Q)

54. Which of the following options is the only CORRECT combination?
(a) (I) (ii) (R) (b) (II) (iii) (S) (c) (III) (iv) (P) (d) (IV) (i) (S)

Next Education India Pvt. Ltd. All rights reserved.